SANT NISCHAL SINGH PUBLIC SCHOOL, YNR

CLASS –III

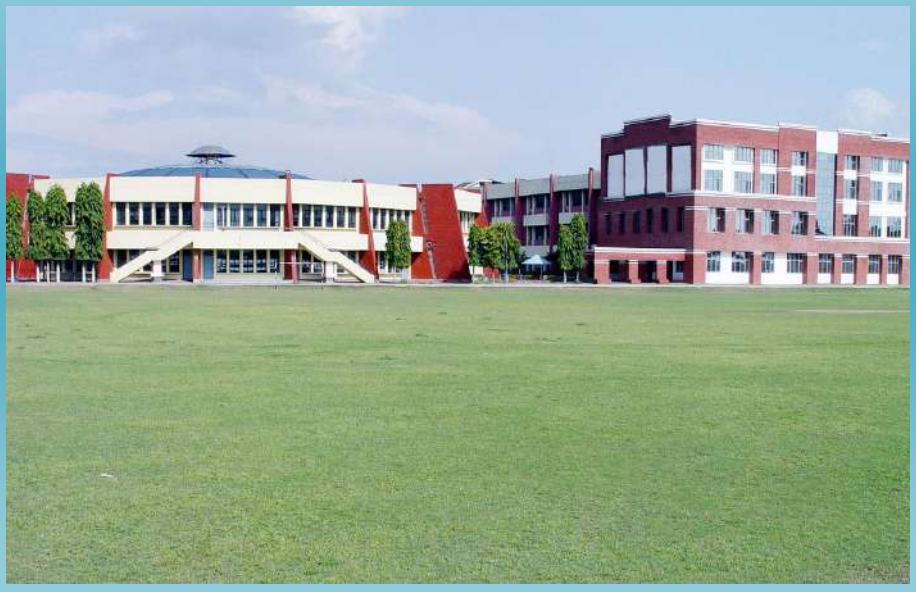

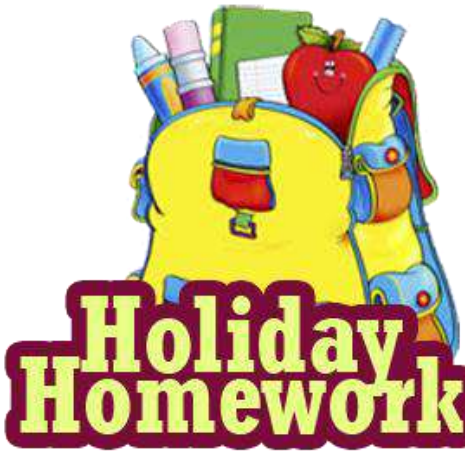

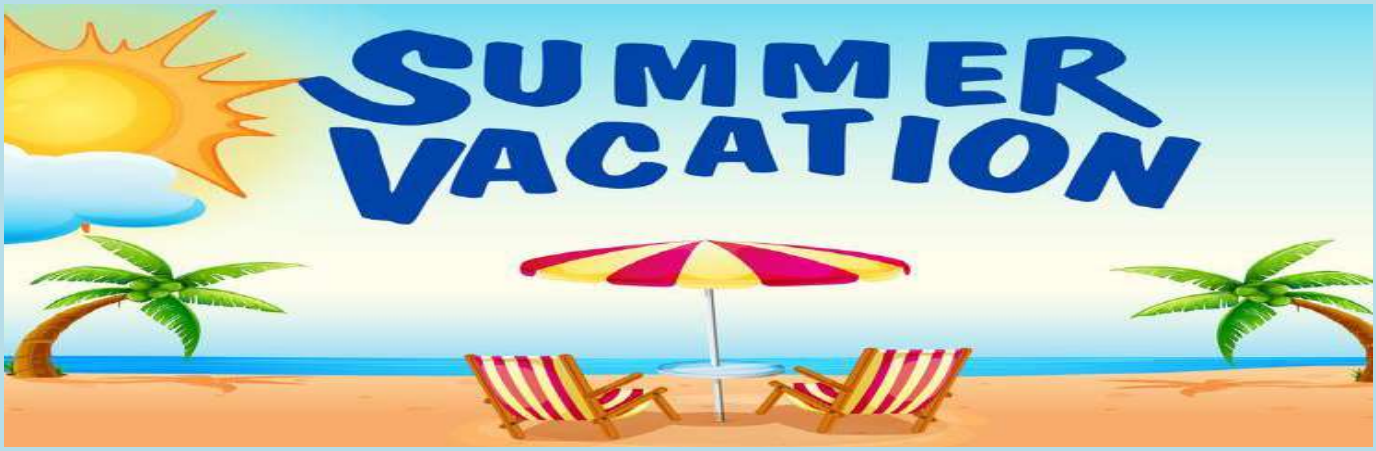

Summer Vacation is an exciting time for students to relax, unwind and enjoy their break from school. It provides an opportunity to recharge, explore new activities and spend quality time with family and friends.

We wish you have a great summer vacation full of joy and sunshine. Have a great time and don't forget that we will be waiting for you back with a bunch of photos from the summer trip.

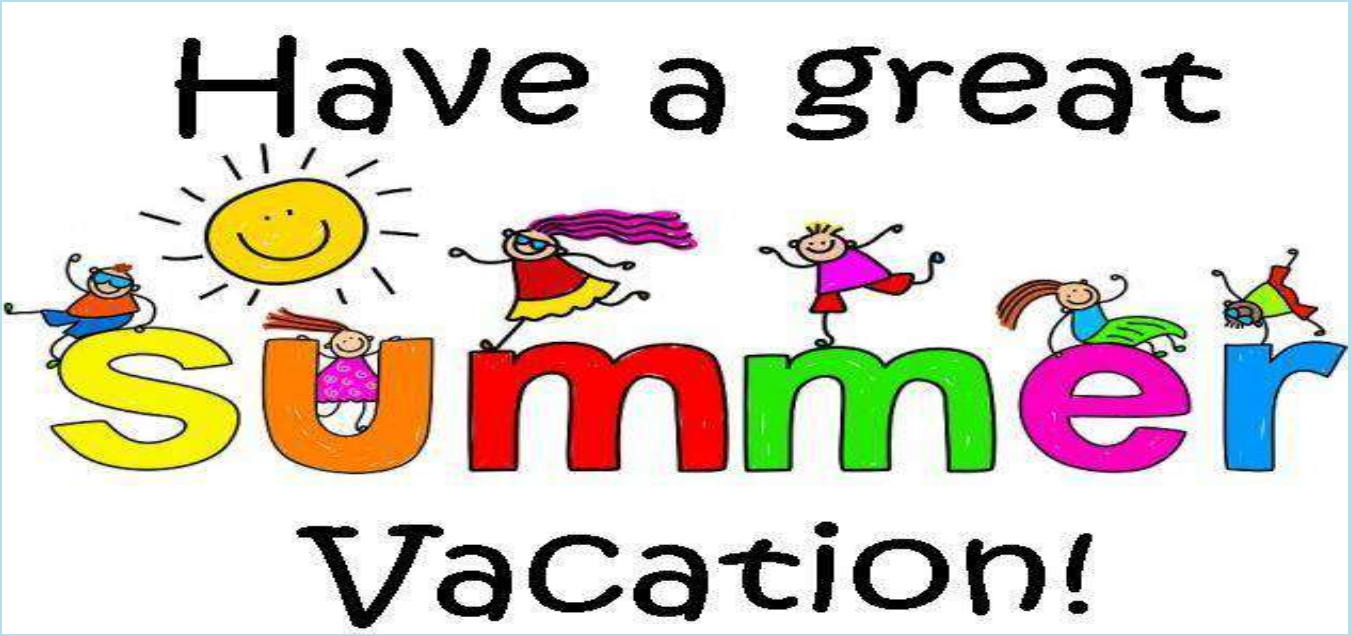

“Success is the sum of small efforts repeated day in and day out”

Dear Parent

Summer Vacation is a time for the children to enjoy and relax. These days are precious and valuable and can be made most from if judiciously used. We should always remind ourselves that children will not remember us for the gifts we shower upon them but will always cherish the time we spent with them. It’s time to nurture young minds, inculcate moral values and narrate family anecdotes to keep them in touch with their roots.

- **Encourage your child to cultivate the reading habit.**
- **Converse regularly with the child, preferably in English.**
- **Encourage your child to take up yoga or any other form of healthy activity during the vacation.**
- **Involve children in household chores.**
- **Enjoy walking with them in parks and appreciate the beauty of nature.**

Few tips to make the vacation a fruitful time for your child.

LEARNING BY DOING

- **Arranging the bag according to the time table.**
- **Wearing school uniform and taking care of belongings.**
- **Polishing shoes and tying shoe laces.**
- **Memorize home address and mobile number of parents.**
- **Keep surroundings clean and things well organized.**
- **Spend quality time with grandparents and make them feel important.**
- **Use magic words like thank you, please, sorry and excuse me quite often.**

General Instructions:-

- **Bring holidays' homework in a well decorated folder.**
- **We are not expecting a work of art completed by parents, just help your ward and encourage him/ her to do the task on their own. Only original work by the child shall be acknowledged.**
- **Project / Homework will be assessed and awarded on the basis of neatness and creativity.**
- **Revise all the work done in class till date.**
- **Do page no: 2,5,9,10,11,12,15 from your art book 'SAPLING JOURNEY OF ART'.**
- **Do loud reading of stories 31 to 33 from 'FITZROY PHONICS READERS BOOK'.**
- **Practice calligraphy with proper cursive strokes (10 pages).**
- **School will re-open on 4th July.**
- **Submit your H.W. on 8th July.**

Activities

Select and do any one activity from each subject as per your interest and availability of material.

English

1) Learn a poem and a speech of your choice. Make a video of the same with actions for oral assessment (no paper reading).
2) Make a collage of any famous personality whom you admire the most and collect information about him/her and compile it in a folder.

MATHS

1. To show different fractions
   a) half
   b) one fourth or quarter
   c) three- fourth
   d) one whole
2. To make a calendar.
3. Prepare a bill of things that you have purchased in summer holidays.
4. Draw a pictograph of different games which you have played in your summer break.
5. Prepare a place value chart upto 10,000 place.

PUNJABI

- ਵਰਨਮਾਲਾ ਨੂੰ With picture ਨਾਲ ਲਿਖੋ |
- ਆਪਣੀ ਪਸੰਦ ਦੀਆਂ ਦੋ ਸਬਜ਼ੀਆਂ ਨੂੰ ਉਗਾਓ ਉਹਨਾਂ ਦੀ ਸ਼ੁਰੂ ਤੋਂ ਅੰਤ ਤੱਕ ਦੀ ਫੋਟੋ ਖਿੱਚੋ ਤੇ ਕਾਪੀ ਉੱਤੇ ਲਗਾਓ |
- ਆਪਣੇ ਮਨ ਪਸੰਦ ਦੇ ਫਲ ਦੀ Picture ਬਣਾਓ ਉਸ ਵਿੱਚ ਰੰਗ ਭਰੋ ਤੇ ਉਸ ਫਲ ਦਾ ਨਾਂ ਲਿਖੋ |

ART

- Make one artistic piece using waste material and give it a heading '**BEST OUT OF WASTE**'.

HINDI

- किसी कविता को याद करके उसकी वीडियो बनाकर अपनी अध्यापिका को भेजें।

Social Studies

- In the scrap book paste five pictures of outdoor and indoor games you play with your friends, parents, grandparents during summer vacation. Write two lines about it.
- Take a black chart paper (half) and make a night sky on the same. Show stars and moon.
  (Hint: Use silver paper to show moon and stars)
- Prepare a bird house using waste plastic bottle / cardboard box.

SCIENCE

- Collect some pictures of plants having tap root system and fibrous root system. Paste it in your practical file.
- Observe and make a list of things you used in your house to keep it clean and tidy. Prepare a file and paste pictures of those activities.
- Make a list of all non- living things that you use starting from brushing your teeth in the morning till you go to bed sleeping at night. Collect the pictures of these things and paste them in a practical file.
- Take an original plant and paste it on a chart. Label its parts.
- Collect dry leaves from your garden. Paste them in your practical file and try to find out their names.

Happy Father's Day

"A dad is someone who holds you when you cry, scolds you when you break the rules,shines with pride when you succeed and has faith in you even when you fail.

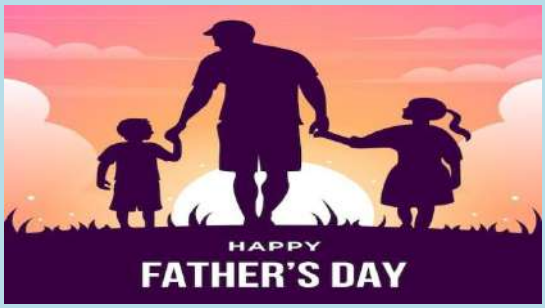

- **Surprise your father with a delicious breakfast made with your own efforts (bread toast) and paste photos of this beautiful memory on A4 size sheet.**

- **5 June is celebrated as "World Environment Day".**
- **<u>Let's plant a tree and see it growing.</u>**
- **We would appreciate if the plant is known to be an air purify plant like Areca palm , Aloe-Vera, Rubber plant , Snake plant , Spider plant.**
- **Use manageable pot which the child can keep in the classroom after summer vacation.**
- **Paste photos of the process on A4 size sheet.**

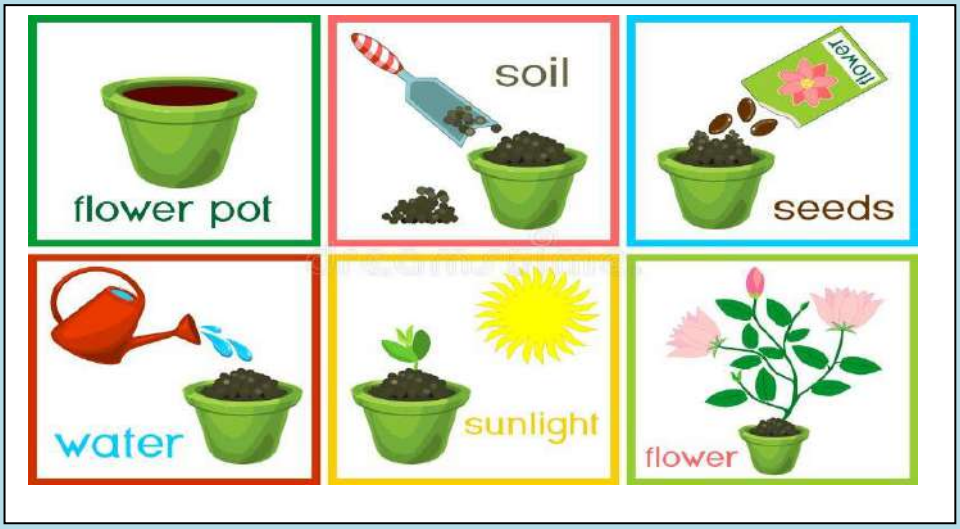

ENGLISH

Q1.

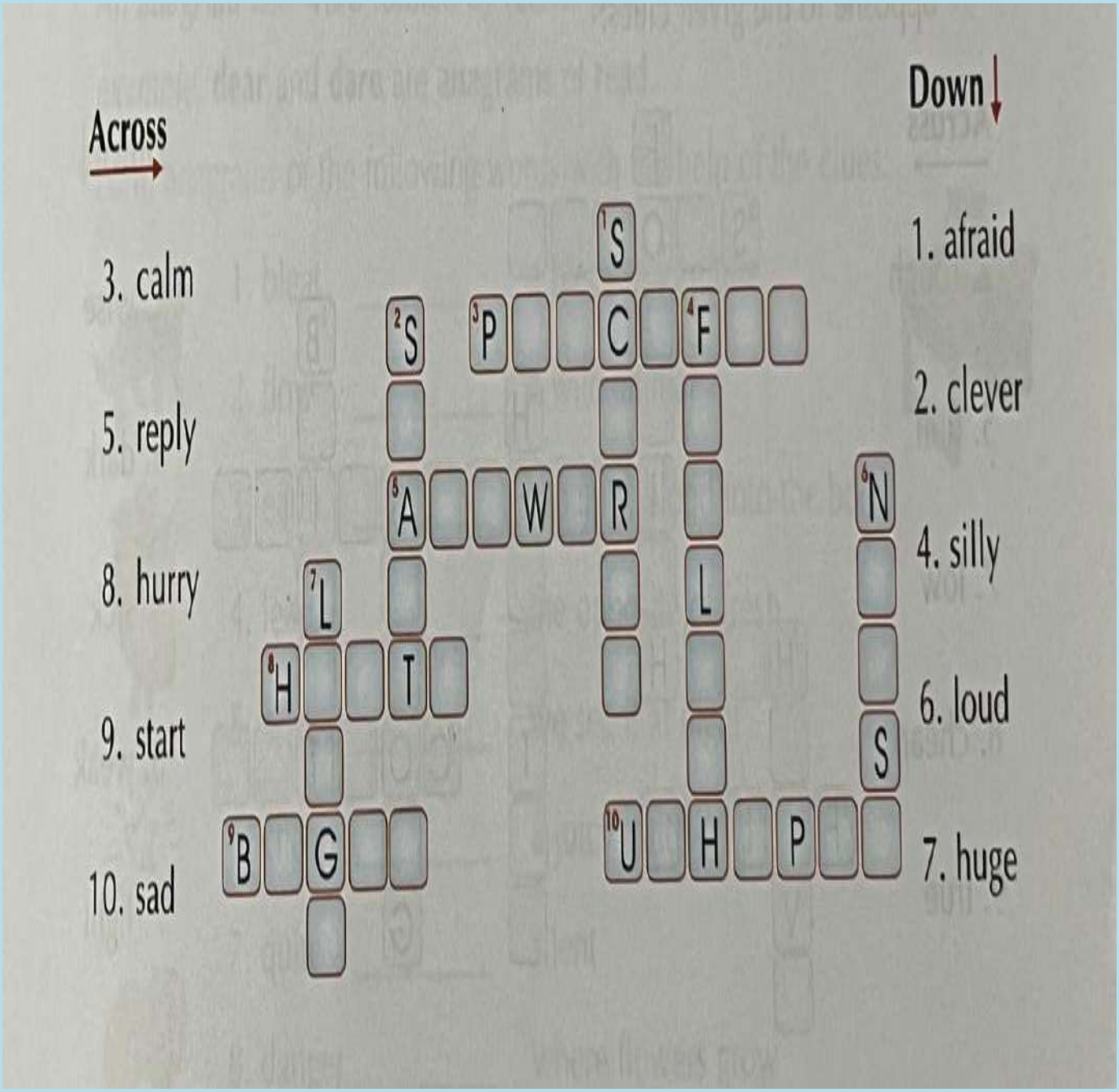

Solve this crossword puzzle by filling in words having meanings similar to the given clues:

Q2.

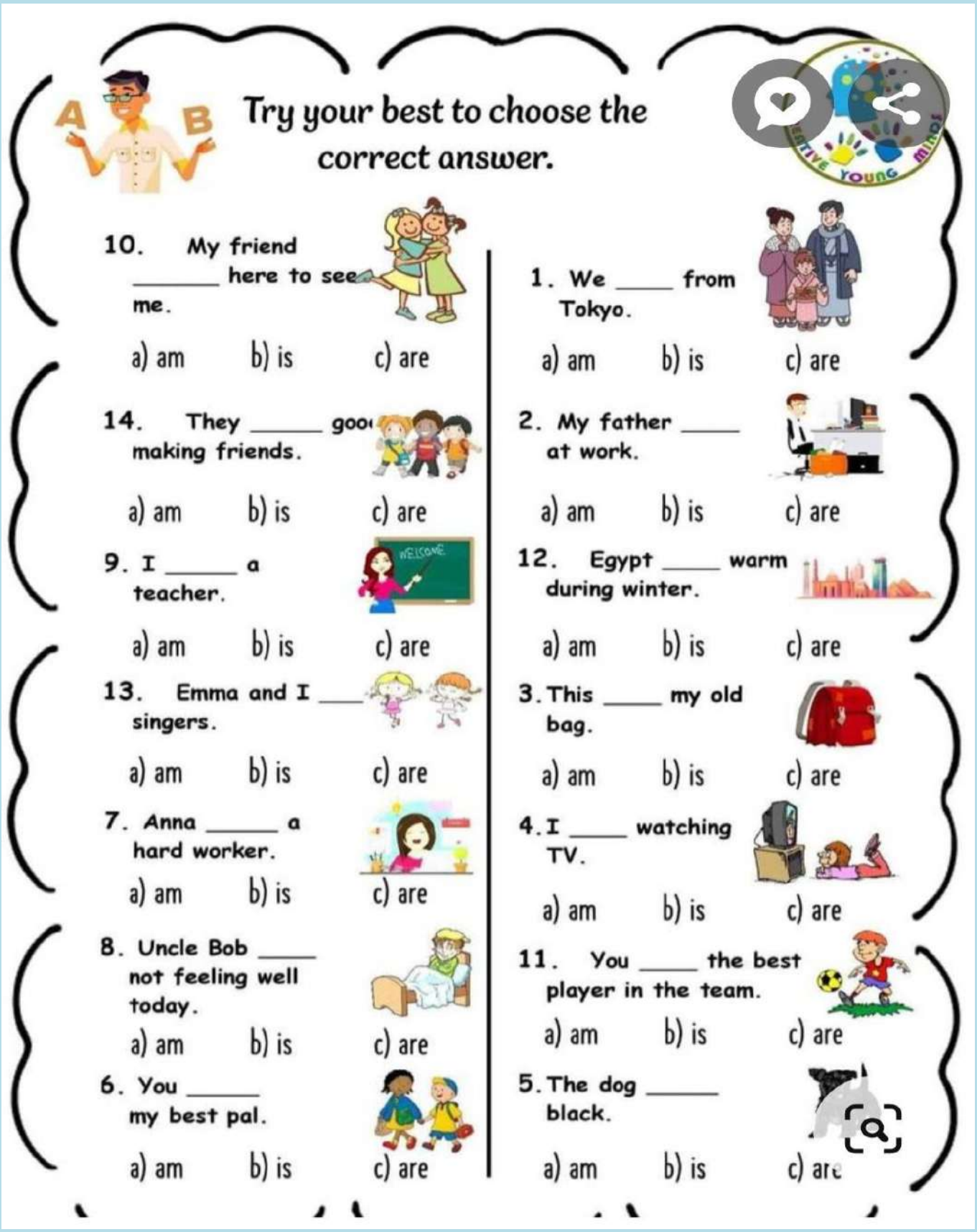

Fill in the blanks with is, am, are:

Try your best to choose the correct answer.

10. My friend _____ here to see me.
a) am b) is c) are

14. They _____ good making friends.
a) am b) is c) are

9. I _____ a teacher.
a) am b) is c) are

13. Emma and I _____ singers.
a) am b) is c) are

7. Anna _____ a hard worker.
a) am b) is c) are

8. Uncle Bob _____ not feeling well today.
a) am b) is c) are

6. You _____ my best pal.
a) am b) is c) are

1. We _____ from Tokyo.
a) am b) is c) are

2. My father _____ at work.
a) am b) is c) are

12. Egypt _____ warm during winter.
a) am b) is c) are

3. This _____ my old bag.
a) am b) is c) are

4. I _____ watching TV.
a) am b) is c) are

11. You _____ the best player in the team.
a) am b) is c) are

5. The dog _____ black.
a) am b) is c) are

Q3:

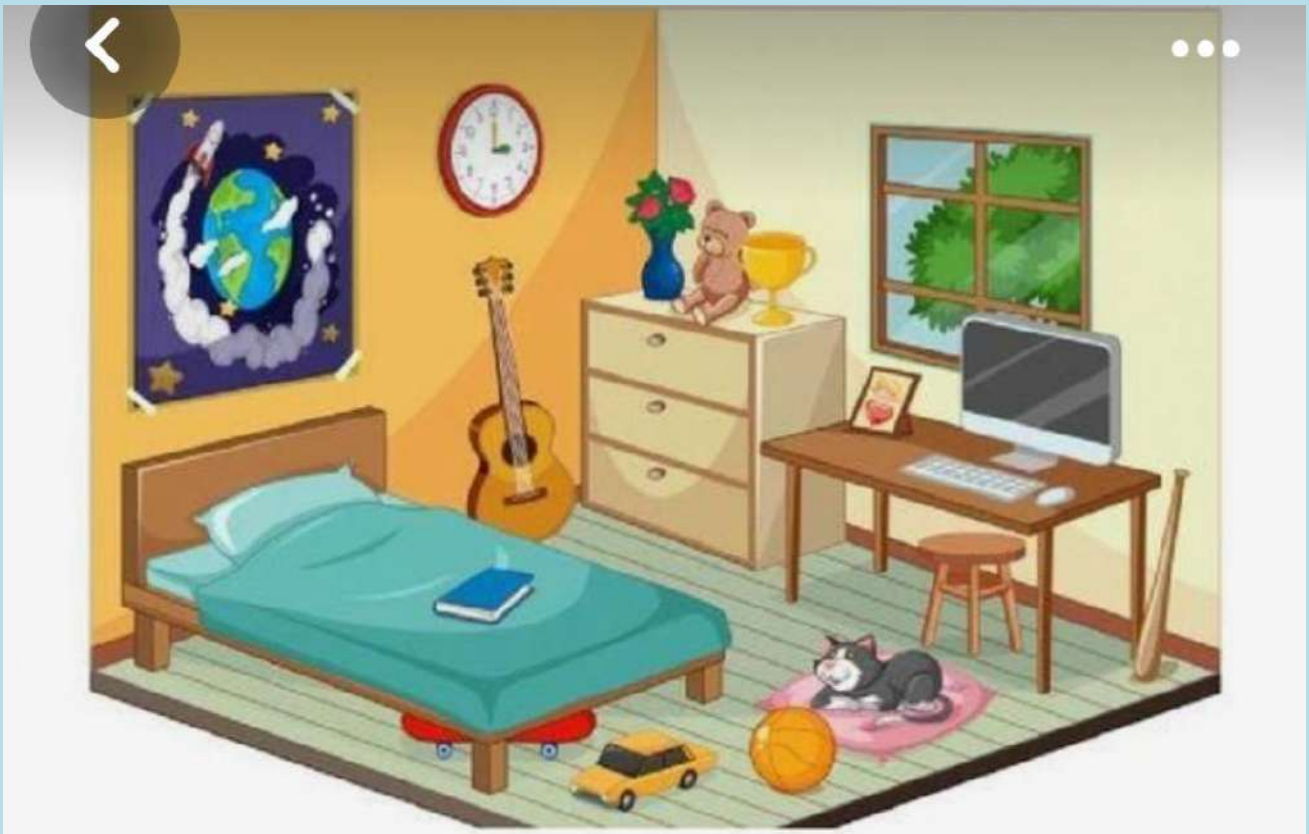

Write correct answer on the basis of your observation:-

TRUE or FALSE

1	There is a clock on the wall.	FALSE	TRUE
2	The book is on the desk.	FALSE	TRUE
3	The cat is sleeping on the bed.	FALSE	TRUE
4	The skateboard is under the desk.	FALSE	TRUE
5	There is a computer in the bedroom.	FALSE	TRUE
6	There are no flowers.	FALSE	TRUE
7	The ball is near the cat.	FALSE	TRUE
8	The window is closed.	FALSE	TRUE
9	The toy car is on the floor.	FALSE	TRUE
10	The guitar is next to the bed.	FALSE	TRUE
11	There is a trophy on the dresser.	FALSE	TRUE
12	The book is opened.	FALSE	TRUE

Q4:-Fill in the blanks with correct adjectives:

ADJECTIVES

Fill in the blanks with the correct adjectives.

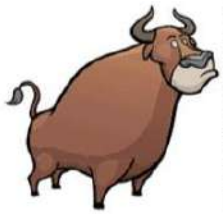

The bull is big and the chicken is _____ .

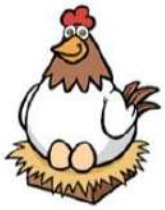

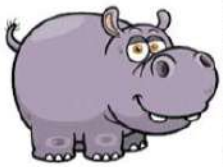

The hippo is _____ and the bunny is light.

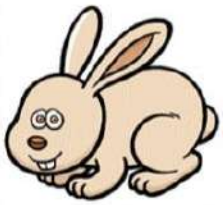

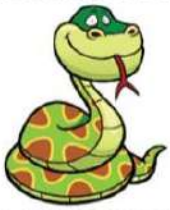

The snake is thin and the elephant is _____.

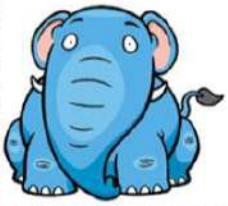

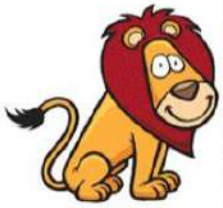

The lion is fast and the tortoise is_____ .

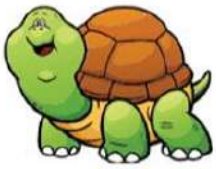

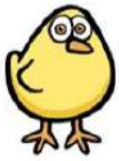

The chick is weak and the horse is_____ .

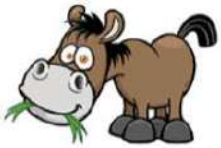

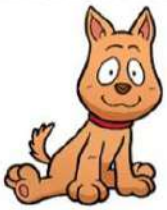

This dog is_____ and this one is old.

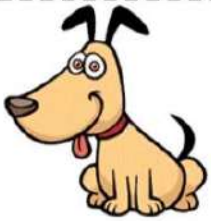

Q5:-

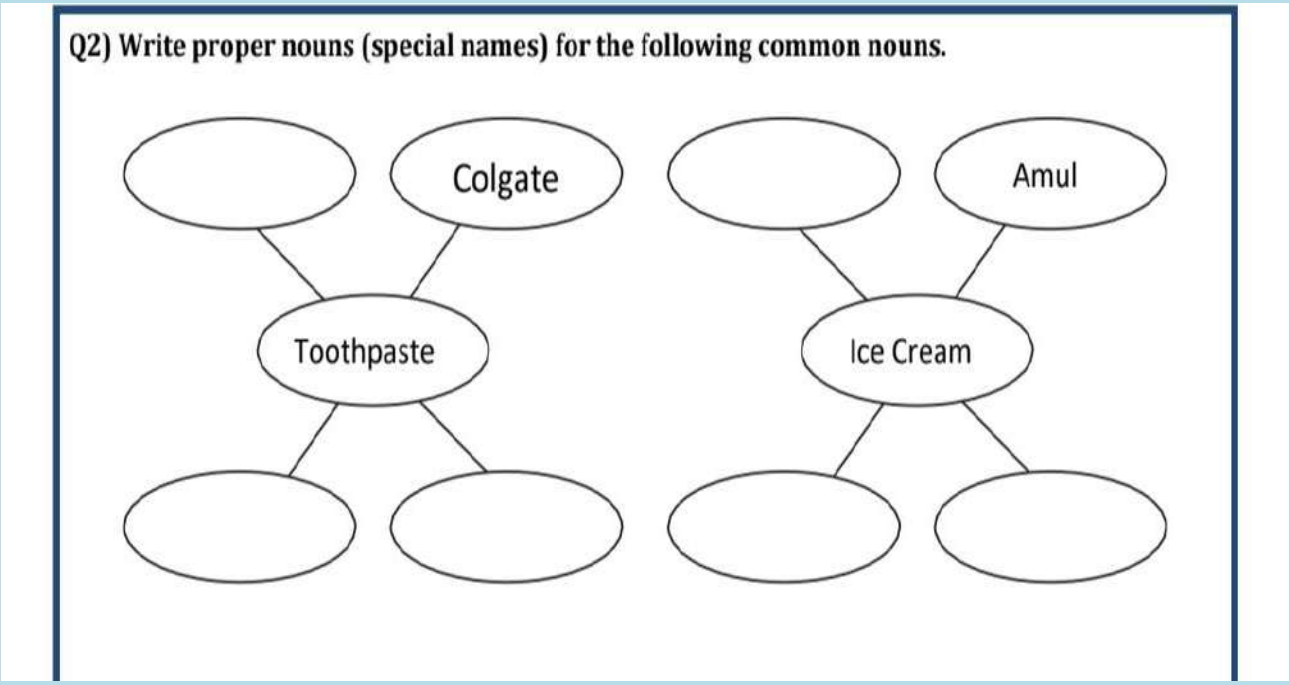

Unleash your imagination-Give some self created brand names to these products. Use the example as shown above-

- **ice cream** _____, _____,_____
- **chocolate** _____,_____,_____
- **water bottle** _____,_____,_____
- **subject** _____,_____,_____
- **cartoon character** _____,_____,_____

MATHS

FILL IN THE BLANKS

1. The answer in addition is its _____.
2. The answer in subtraction is its _____.
3. 0 + 2,468 = _____.
4. _____ + 0 =9,462
5. 34,682 – 0 = _____.
6. 80,026 + 4,369 = 4,369 +_____

ADD THE FOLLOWING:

a)
```
  6426
+  262
_______

_______
```

b)
```
  2640
+  326
_______

_______
```

c)
```
  5727
+ 1623
_______

_______
```

d)
```
    26
    12
+  163
_______

_______
```

b)
```
  36421
  42103
+ 51634
_________

_________
```

c)
```
  84326
   1803
+ 36514
_________

_________
```

ARRANGE & SUBTRACT THE FOLLOWING

(a)4625 – 1673

(b) 5642 – 2483

(c) 6080 – 1284

(d)9000 – 7384

(e) 39486 - 75382

(f) 97342 -- 93201

(g)90000 – 51495

(h) 20500 – 12645

Q3.Fill in the blanks

a) 789 x 0 = _____

b) 5678 x 1 = _____

c) 1000 less than 6743 = _____

d) 100 more than 12345 = _____

e) 5678 + 4567 = _____ + 5678

f) 564 x3 = _____

Q4 . a)Which is the biggest number ? 652, 6215, 6265 , 6167 , 6678

b) Form the smallest and greatest numbers using the digits 0,2,1,7

c) Write in columns and find the sum. 1070 + 4325

d) Make 1000 i) 300 + _____ 1000 ii) 896 + _____ = 1000

e) What is the product of 242 and 4 ?

Q5 . Find the difference a) 5661 – 1522 b) 3129 and 128 . Add 941 to this difference .

Q6. a) The cost of a bed sheet is Rs 375 . How much money is needed to buy 9 bed sheets ?

b) A school has 505 desks . 2 children can sit at one desk . How many children can sit at the desks ?

c) A shop has 6020 balloons . Of these 3099 are red balloons. How many balloons are not red ?

d) The sum of two numbers is 8546. If one of the numbers is 2399, Find the other number .

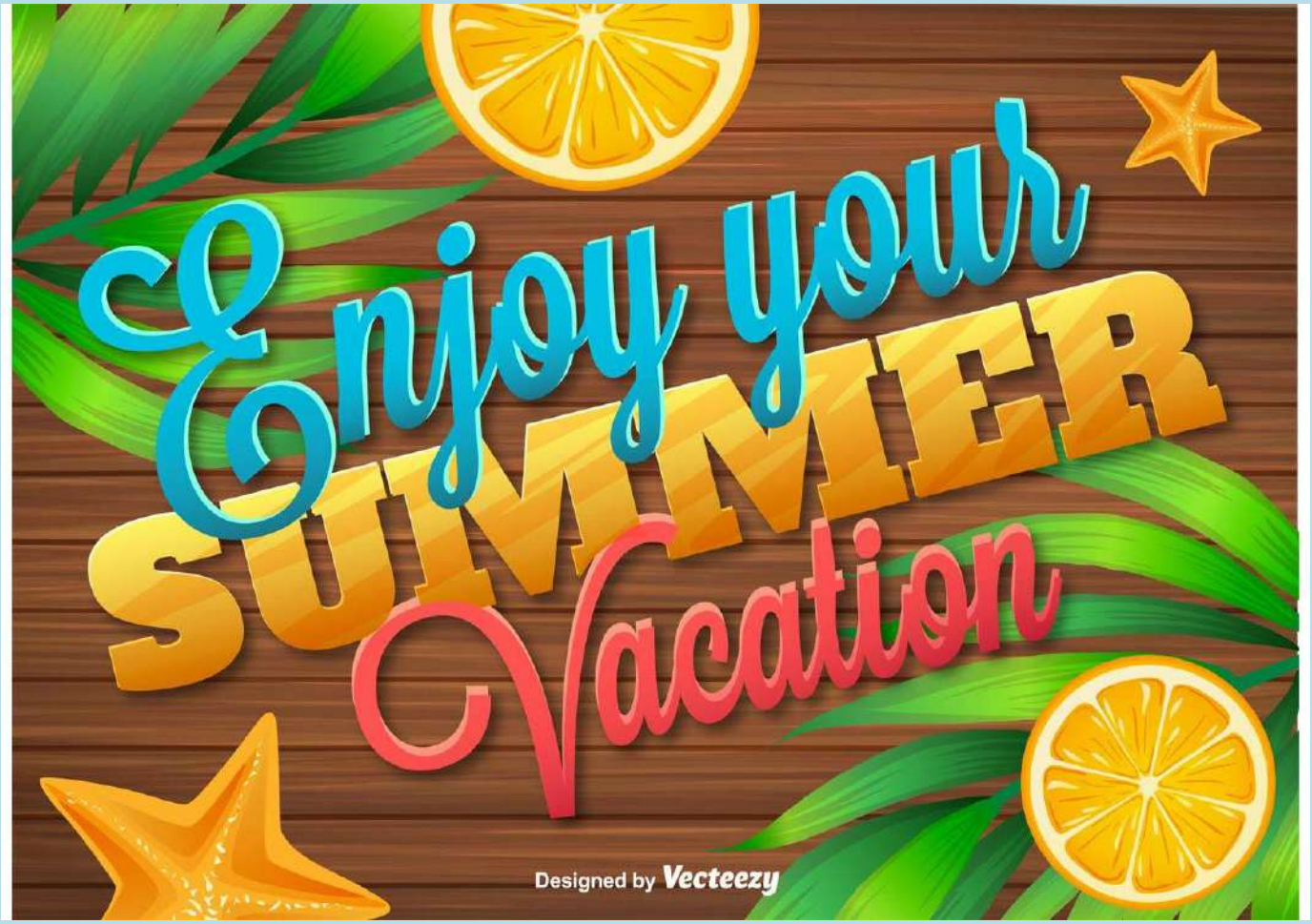
Enjoy your
SUMMER
Vacation
Designed by Vecteezy